Creación de relojes Nombre:

Dibuje la manecilla de las horas y los minutos en el reloj para que represente la hora mostrada.

1) 6:45

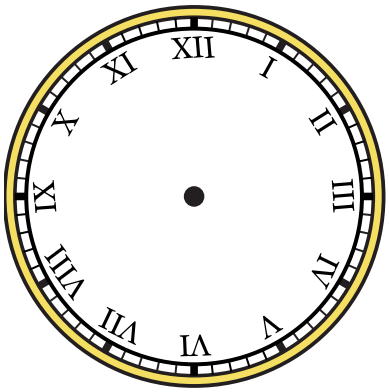

2) 3:25

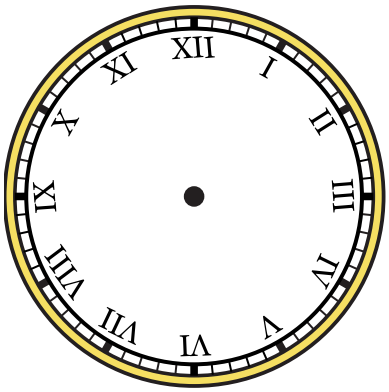

3) 4:20

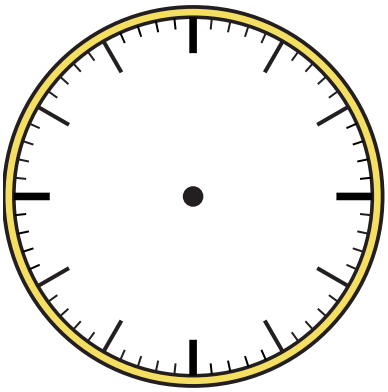

4) 8:55

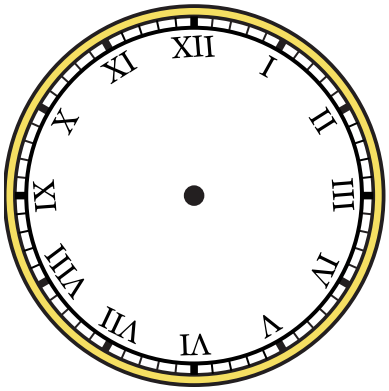

5)

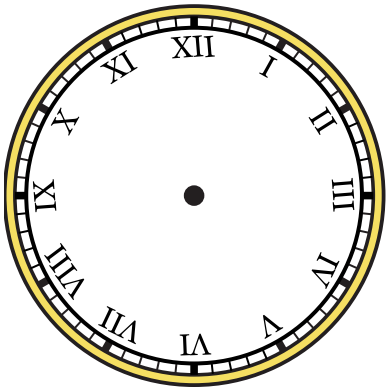

12:50

6) 9:55

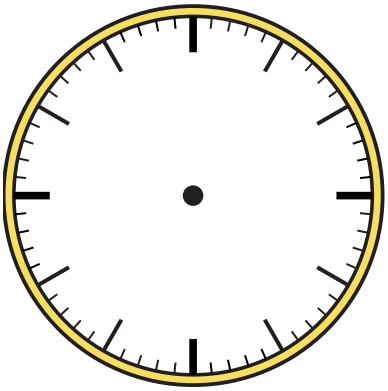

7) 3:00

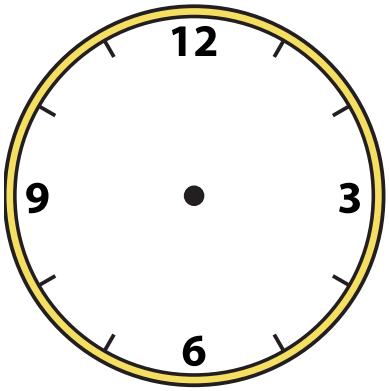

8)

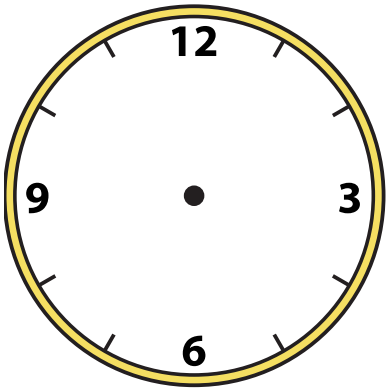

11:05

9) 3:30

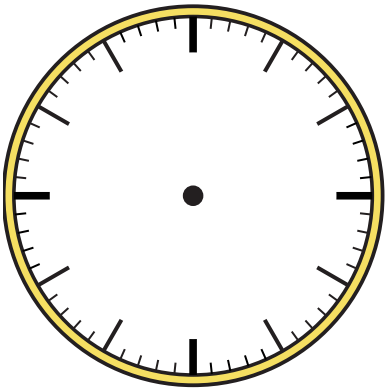

Creación de relojes

Nombre: **Clave De Respuestas**

Dibuje la manecilla de las horas y los minutos en el reloj para que represente la hora mostrada.

1) 6:45

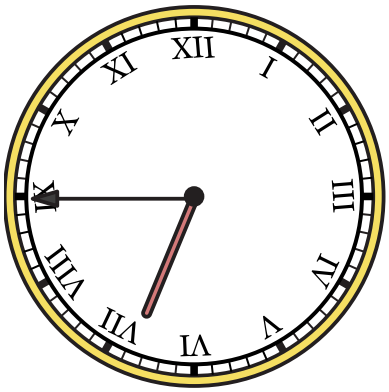

2) 3:25

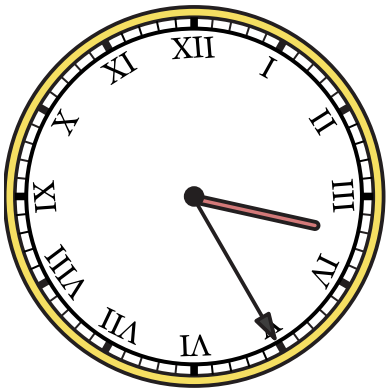

3) 4:20

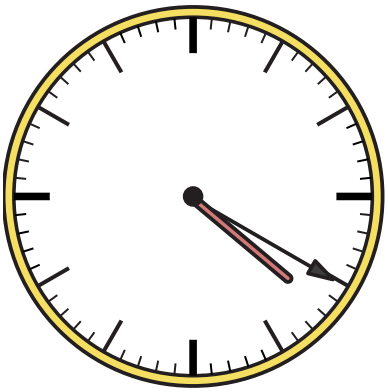

4) 8:55

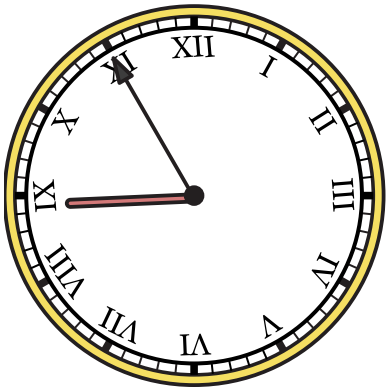

5)

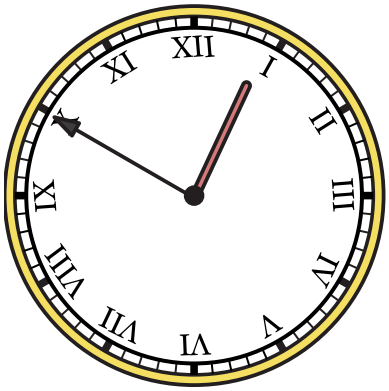

12:50

6) 9:55

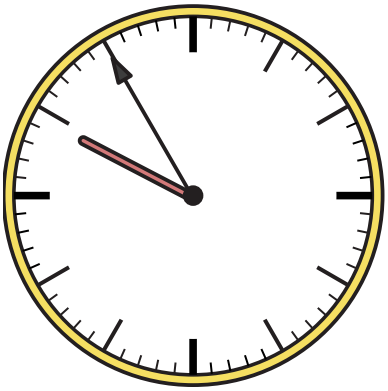

7) 3:00

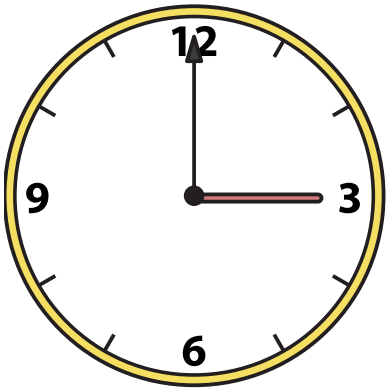

8)

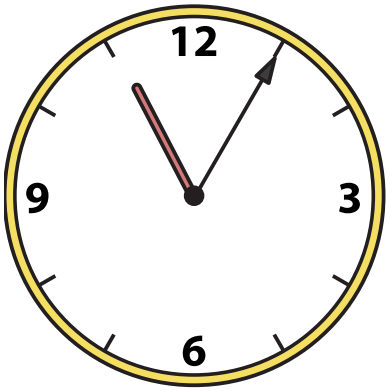

11:05

9) 3:30

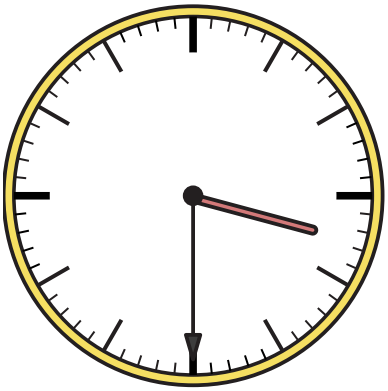