Creación de relojes Nombre:

Dibuje la manecilla de las horas y los minutos en el reloj para que represente la hora mostrada.

1)

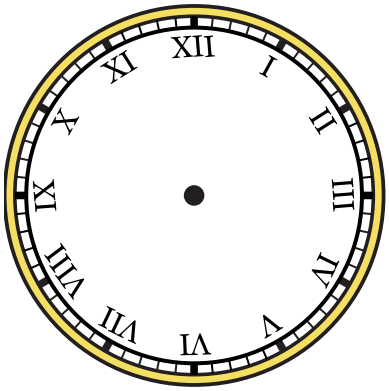

12:00

2)

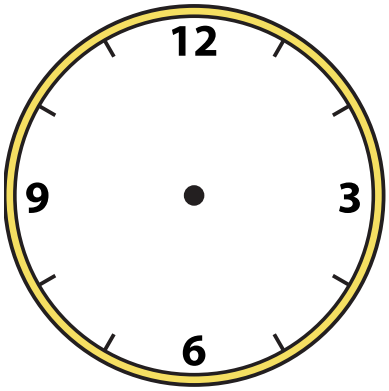

12:00

3) 7:30

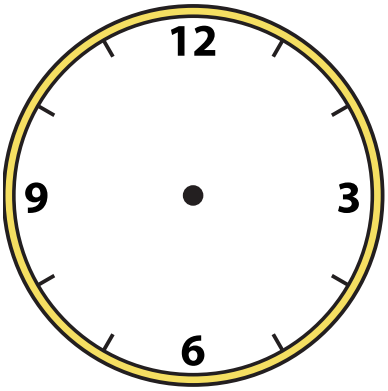

4) 1:15

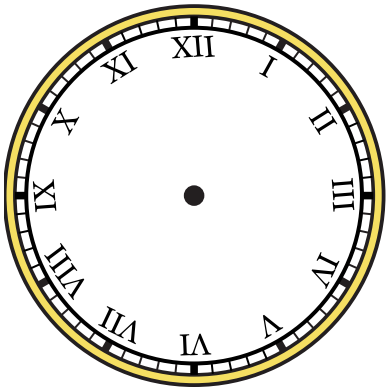

5) 4:30

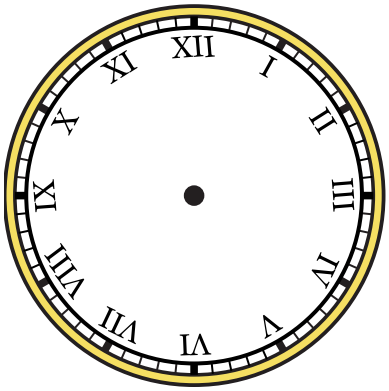

6) 4:15

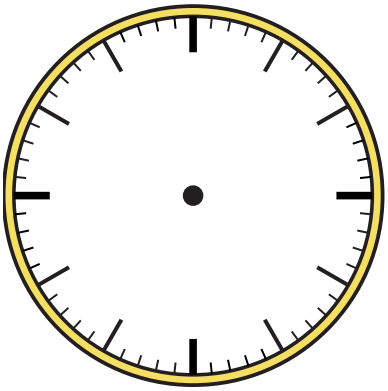

7) 9:15

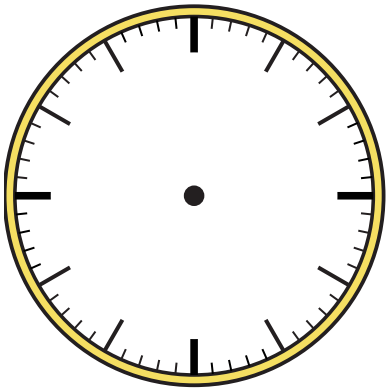

8) 9:45

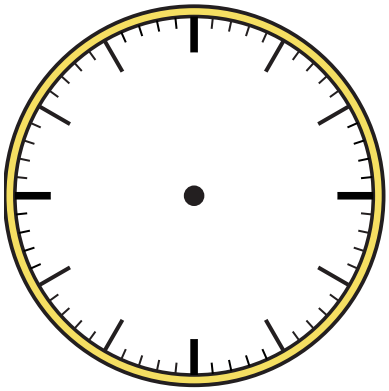

9) 1:30

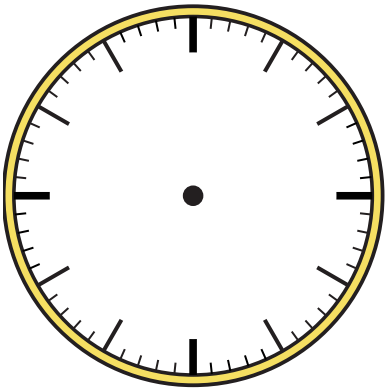

Creación de relojes

Nombre: **Clave De Respuestas**

Dibuje la manecilla de las horas y los minutos en el reloj para que represente la hora mostrada.

1)

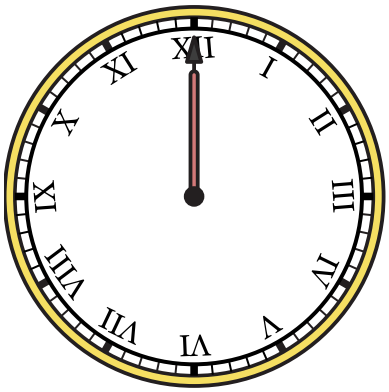

12:00

2)

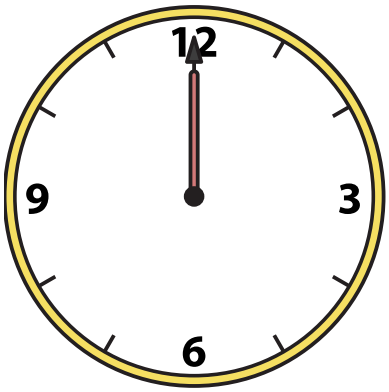

12:00

3) 7:30

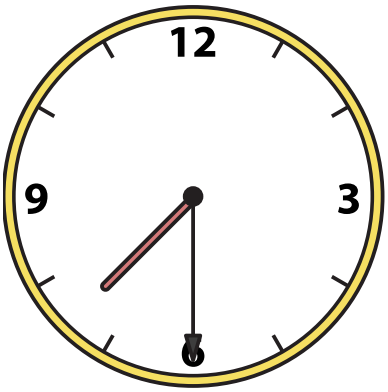

4) 1:15

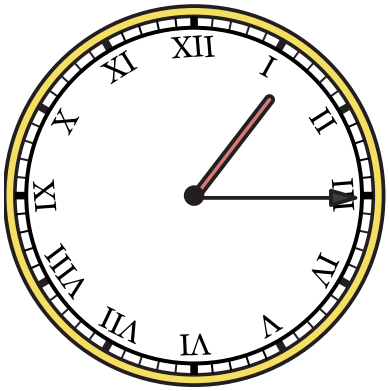

5) 4:30

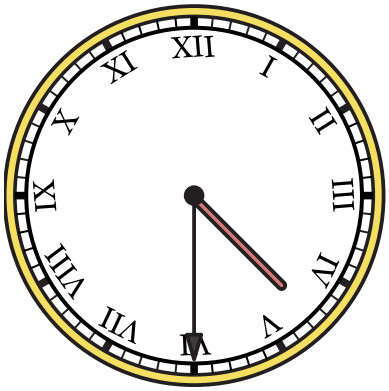

6) 4:15

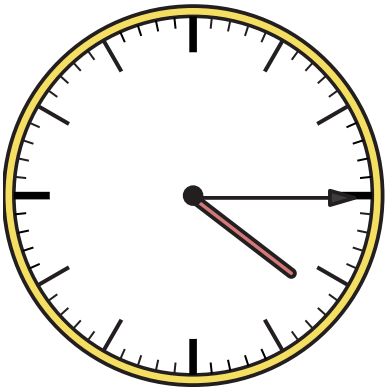

7) 9:15

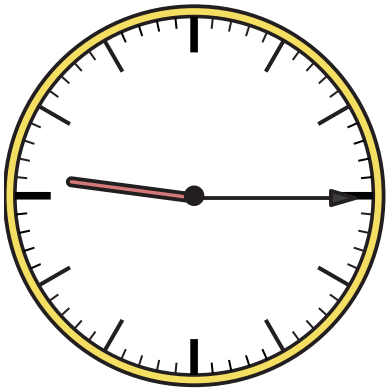

8) 9:45

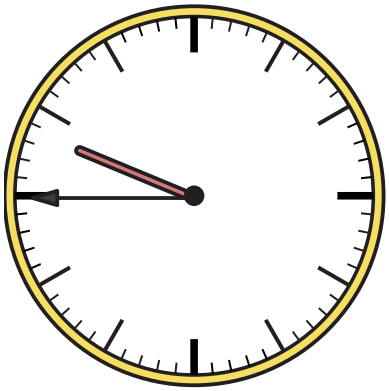

9) 1:30

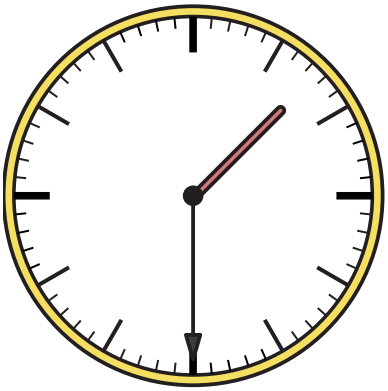