Igualando la Suma

Nombre:

Exprese el problema visual como una ecuación con respuesta.

1) 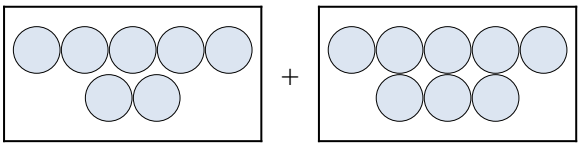

2) 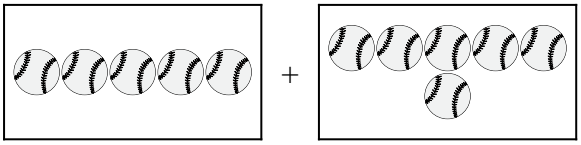

3) 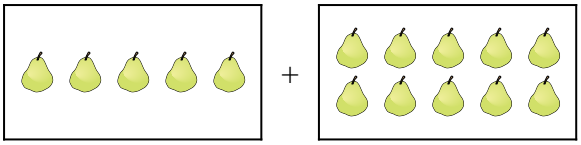

4) 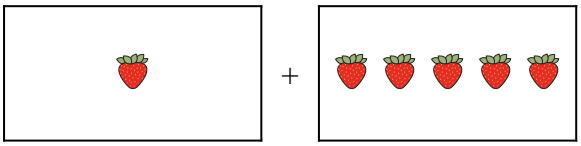

5) 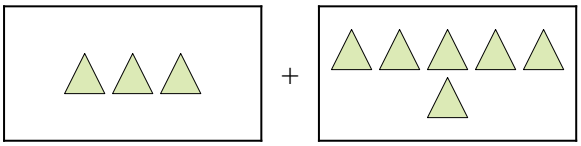

6) 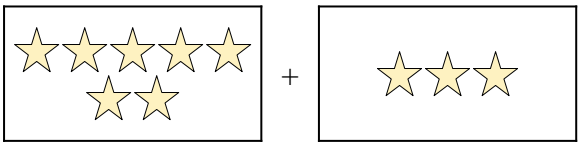

7) 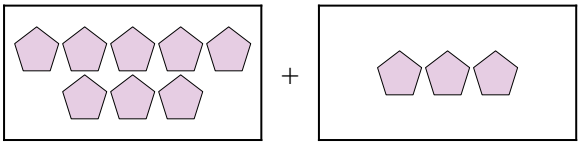

8) 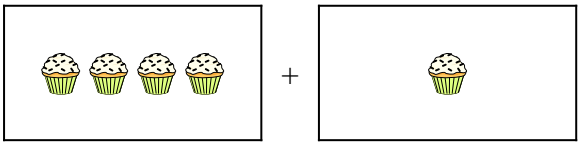

9) 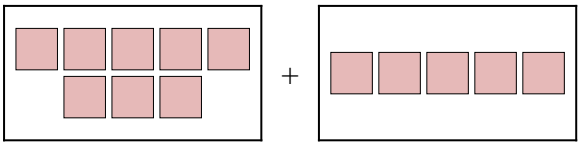

10) 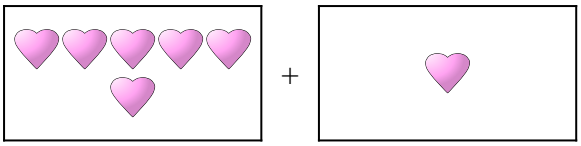

Respuestas

1. _____
2. _____
3. _____
4. _____
5. _____
6. _____
7. _____
8. _____
9. _____
10. _____

1-10	90	80	70	60	50	40	30	20	10	0

Igualando la Suma

Nombre: **Clave De Respuestas**

Exprese el problema visual como una ecuación con respuesta.

1) 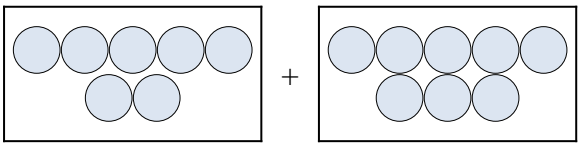

2) 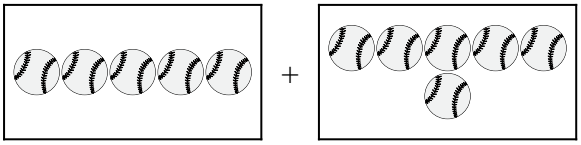

3) 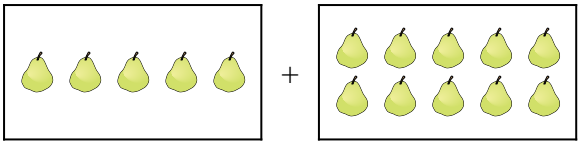

4) 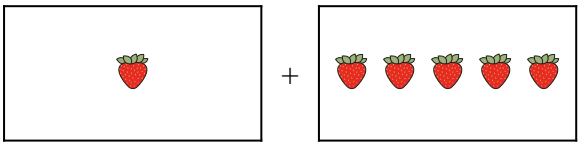

5) 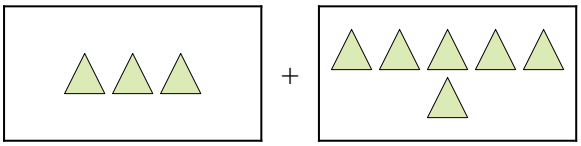

6) 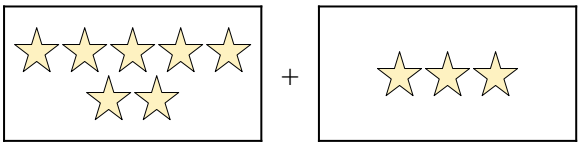

7) 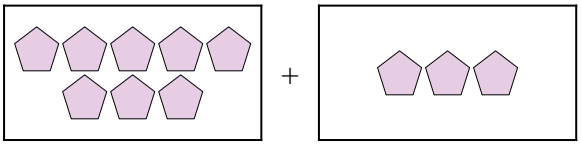

8) 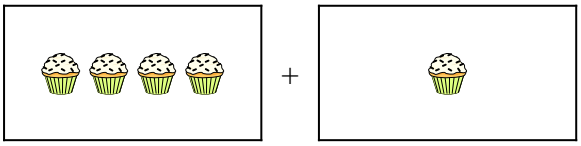

9) 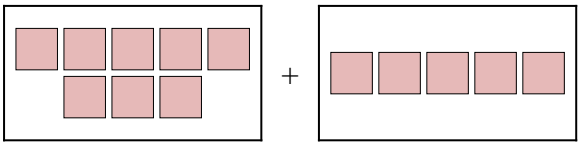

10) 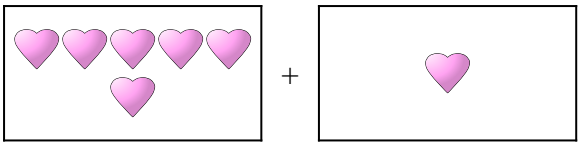

Respuestas

1. **7 + 8 = 15**
2. **5 + 6 = 11**
3. **5 + 10 = 15**
4. **1 + 5 = 6**
5. **3 + 6 = 9**
6. **7 + 3 = 10**
7. **8 + 3 = 11**
8. **4 + 1 = 5**
9. **8 + 5 = 13**
10. **6 + 1 = 7**

1-10	90	80	70	60	50	40	30	20	10	0